Name: _____

More and Fewer

Color the box that has **more** hearts.

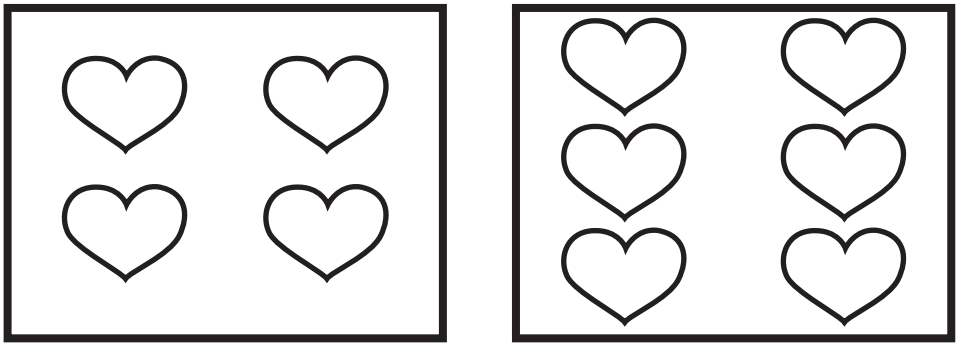

Color **more than** 5 stars

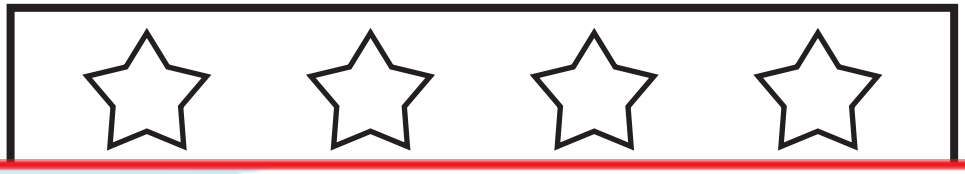

4 diamonds.

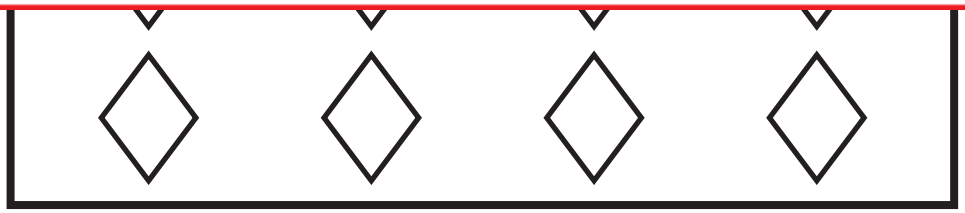

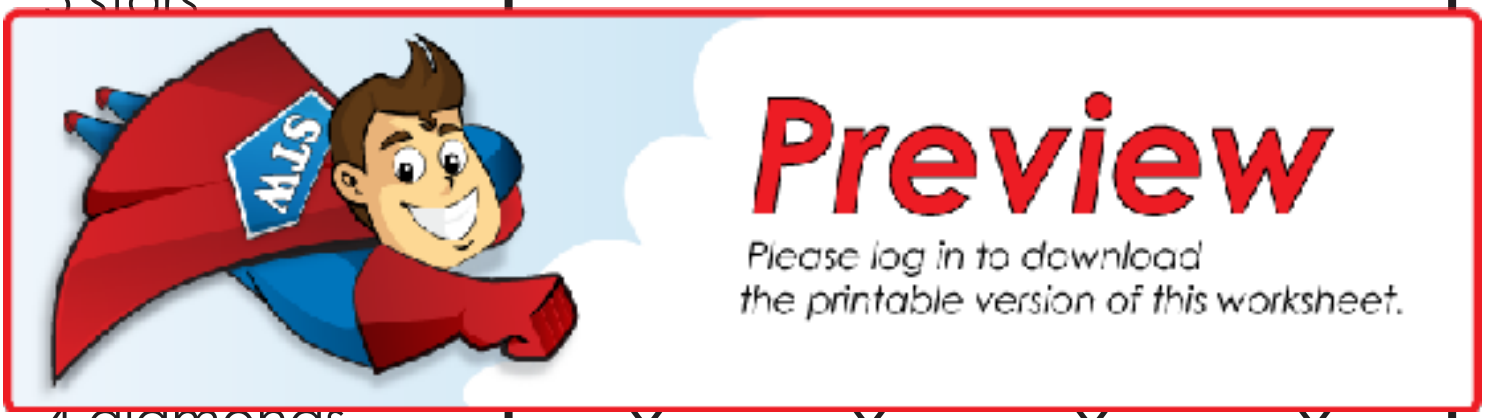

Max has 4 pens.
Pat has 1 pen.

Who has **fewer** pens? _____