Name: _____

Daily Math Practice

B

141

Math Buzz

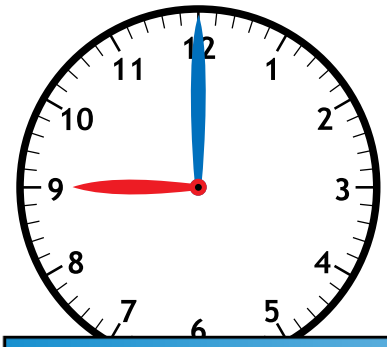

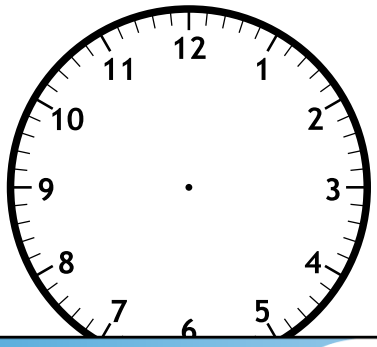

The second grade field trip starts at 9:00 a.m. and ends 3 hours later. Draw the clock hands to show what time the field trip ends.

Subtract.

Take 4 away from 21.

_____

_____ **= 18 – 12**

26
8

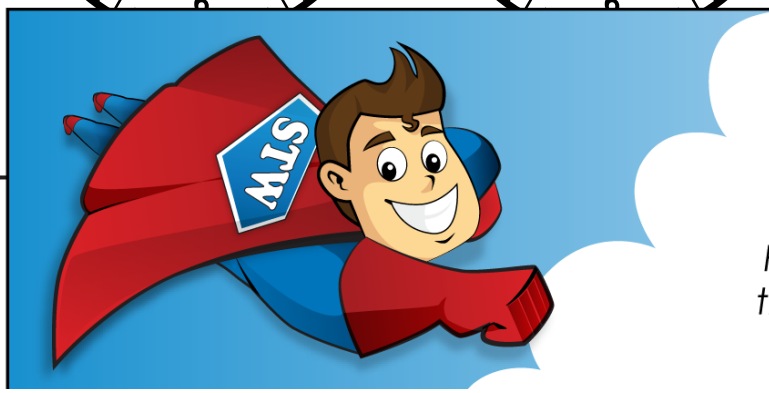

Preview

Please log in to download the printable version of this worksheet.

_____, _____, _____, _____, _____

Add.

23
34
15
+ 29

Draw a line that is 7 centimeters long and label the line C.

Draw a line that is 11 centimeters long and label the line D.

How much longer is Line D than Line C?

answer: _____ **centimeters**

Name: _____

Daily Math Practice

B

142

Math Buzz

Subtract.

	Hundreds	Tens	Ones
	3	0	0
–		6	4

Veda bought a pack of gummy bears for 39¢. She paid with 50¢. How much change did she receive?

a. 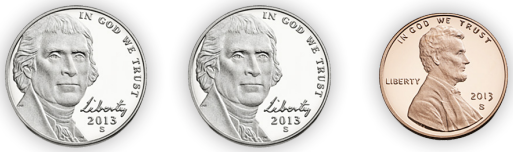

b. 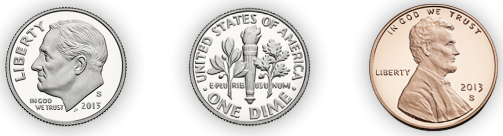

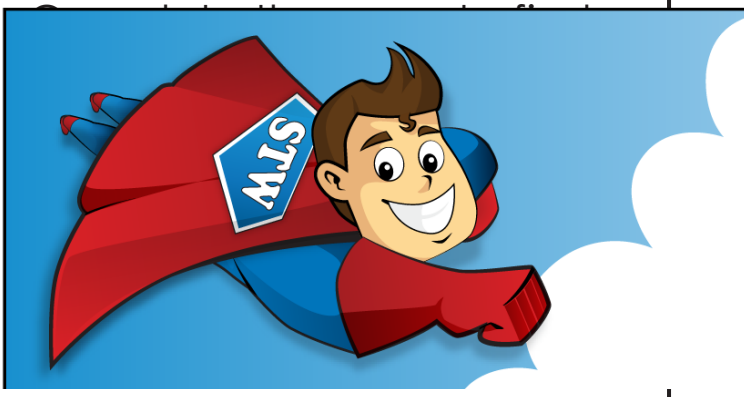

Preview

Please log in to download the printable version of this worksheet.

2 rows of 4

_____ + _____ = _____

12 tens = ☐

a. 12 **b.** 120

Preston started with 177 points in his video game. He completed two levels and earned 96 more points. How many points does Preston have total?

?	
177	96

answer: _____ **points**

Name: _____

Daily Math Practice

B

143

Math Buzz

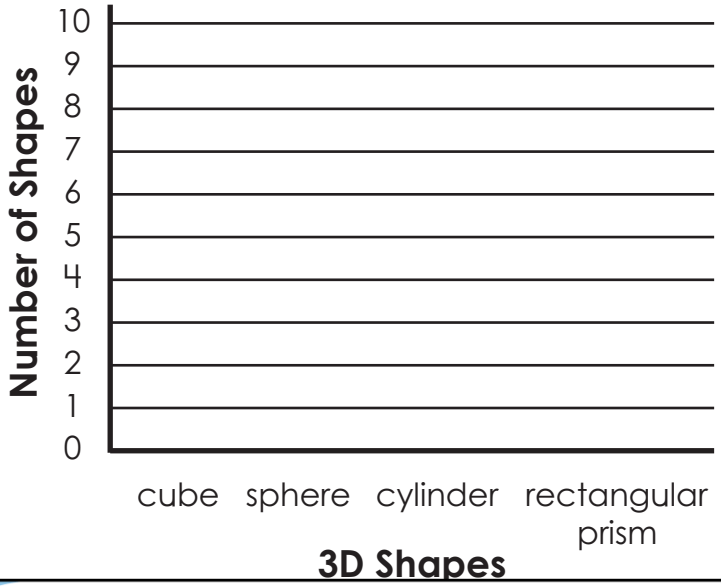

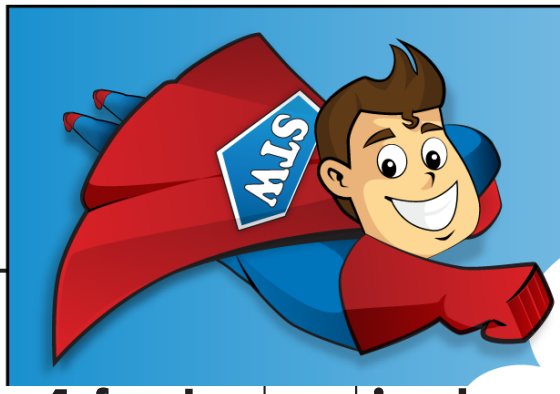

Mr. Otto's students found 3D shapes in their classroom. Use the tally chart to complete the graph, then answer the questions.

Classroom Shapes	
cube	~~IIII~~
sphere	II
cylinder	IIII
rectangular prism	?

Preview

Please log in to download the printable version of this worksheet.

1 foot = ☐ inches

a. 6 **b.** 12

Fill in the missing number.

62 + ☐ = 70

in standard form.

5 hundreds 4 tens 3 ones

300 + 50 + 4

four hundred thirty-five

_____ _____ _____

Jace bought a bag of potato chips for 65¢. He paid with a one dollar bill. How much change did he receive?

a. 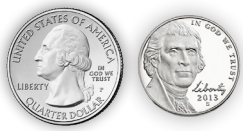

b. 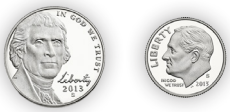

c. 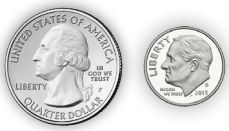

Name: _____

Daily Math Practice

B

144

Math Buzz

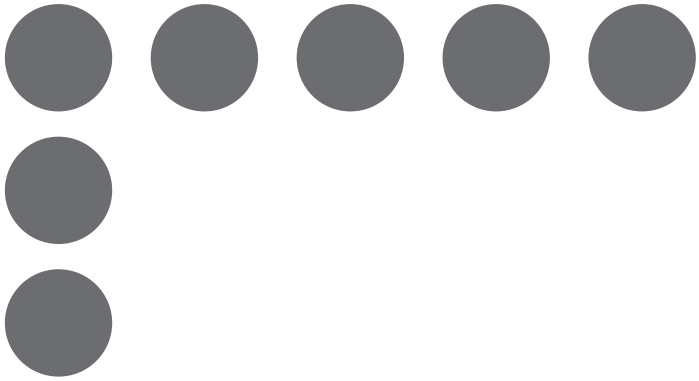

Complete the array to find the total number of circles.

3 rows of 5

a. 160 **b.** 16

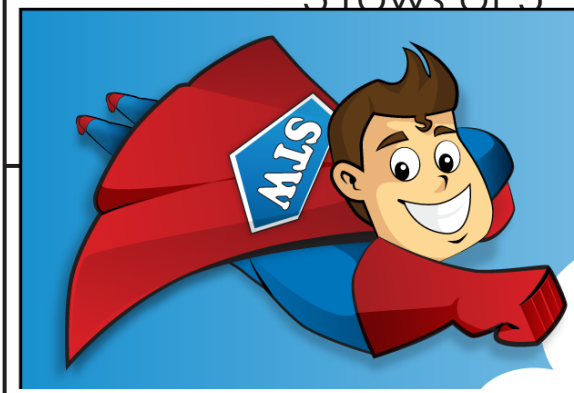

There were 21 first grade students, 24 second grade students, and 18 kindergarten students that were in Parkside Primary School's talent show. How many total students were in the talent show?

answer: _____ **students**

Preview

Please log in to download the printable version of this worksheet.

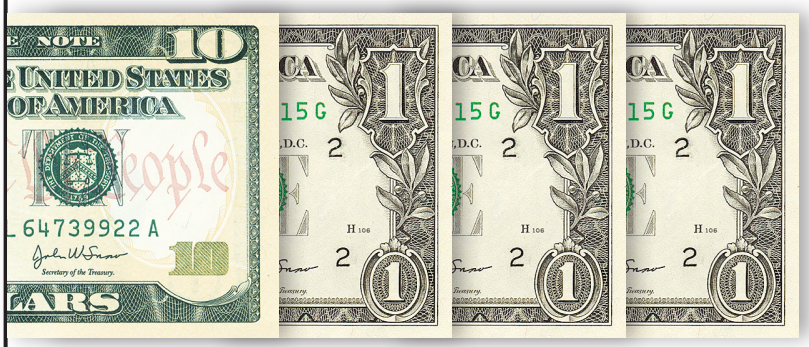

Find the total value of the money shown.

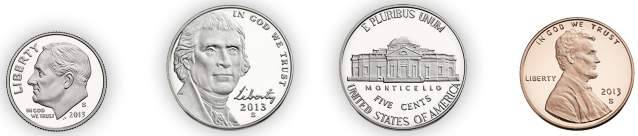

answer: _____

Name: _____

Daily Math Practice

B

145

Math Buzz

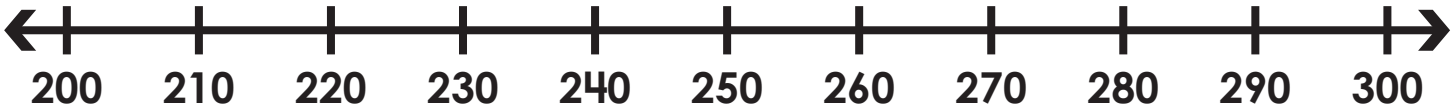

Mark 220 on the number line.

Circle the number 220 is closer to. **200** **300**

Subtract.

Find the difference between 17 and 11.

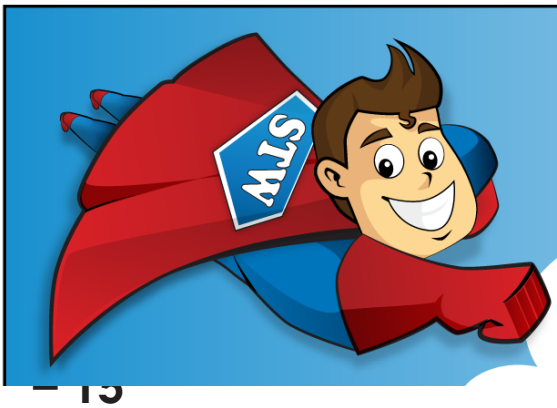

Nessa and her friend had a contest to see who could do a handstand longer. Nessa did her handstand for 105 seconds and her friend did a handstand for

Preview

Please log in to download the printable version of this worksheet.

– 15

answer: _____ **seconds**

Shade one fourth.

Shade two fourths.

Shade three fourths.

Shade four fourths.

Circle the shape that shows 1 whole shaded.

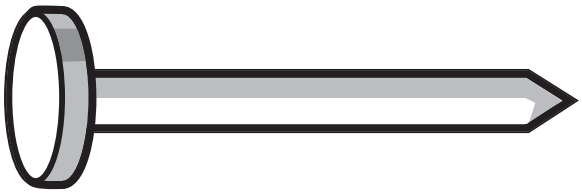

Measure the nail to the nearest inch and the nearest centimeter.

Length in inches: _____

Length in centimeters: _____

Math Buzz ANSWERS

Daily Math Practice **B** 141-145

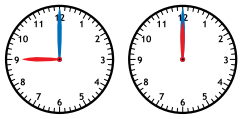

The second grade field trip starts at 9:00 a.m. and ends 3 hours later. Draw the clock hands to show what time the field trip ends.

Subtract.

Take 4 away from 21.

17

6 = 18 – 12

116
~~26~~
– 9
17

Count on by 10s from 407 to 497.

407, 417, 427,
437, 447, 457,
467, 477, 487,
497

Add.

2
23
34
15
+ 29
101

Draw a line that is 7 centimeters long and label the line C.

Line C

Draw a line that is 11 centimeters long and label the line D.

Line D

How much longer is Line D than Line C?

answer: 4 **centimeters**

Subtract.

	Hundreds	Tens	Ones
	2 ~~3~~	9 ~~10~~ ~~0~~	10 ~~0~~
–		6	4
	2	3	6

Veda bought a pack of gummy bears for 39¢. She paid with 50¢. How much change did she receive?

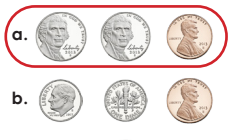

Complete the array to find the total number of squares.

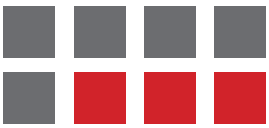

2 rows of 4

Choose the missing number.

12 tens = ☐

a. 12 **b.** 120

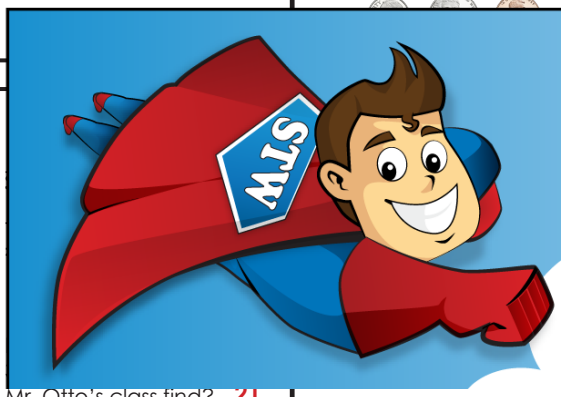

Preston started with 177 points in his video game. He completed two levels and earned 96 more points. How many points does Preston have total?

177 + 96 = 273

Preview

Please log in to download the printable version of this worksheet.

Mr. Otto's class find? 21

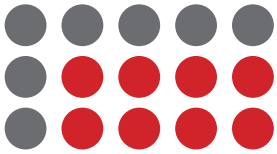

Complete the array to find the total number of circles.

3 rows of 5

5 + 5 + 5 = 15

There were 21 first grade students, 24 second grade students, and 18 kindergarten students that were in Parkside Primary School's talent show. How many total students were in the talent show?

21 + 24 + 18 = 63

answer: 63 **students**

Choose the missing number.

16 tens = ☐

a. 160 **b.** 16

Subtract.

	Hundreds	Tens	Ones
	4 ~~5~~	9 ~~10~~ ~~0~~	10 ~~0~~
–	1	8	2
	3	1	8

Find the total value of the money shown.

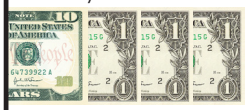

$10.00 $11.00 $12.00 $13.00

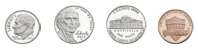

$13.10 $13.15 $13.20 $13.21

answer: $13.21

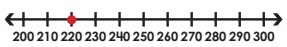

Mark 220 on the number line.

Circle the number 220 is closer to?

200 **300**

Subtract.

Find the difference between 17 and 11.

6

21 = 29 – 8

114
~~24~~
– 15
9

Nessa and her friend had a contest to see who could do a handstand longer. Nessa did her handstand for 105 seconds and her friend did a handstand for 58 seconds. How much longer did Nessa do a handstand for than her friend?

105 – 58 = 47

answer: 47 **seconds**

Shade one fourth.

Shade two fourths.

Shade three fourths.

Shade four fourths.

Circle the shape that shows 1 whole shaded.

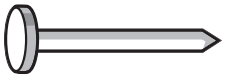

Measure the nail to the nearest inch and the nearest centimeter.

Length in inches: 3 in

Length in centimeters: 8 cm