Name: _____

Decimals: Hundredths and Tenths

Write the decimal and the fraction of each shaded part.

a.

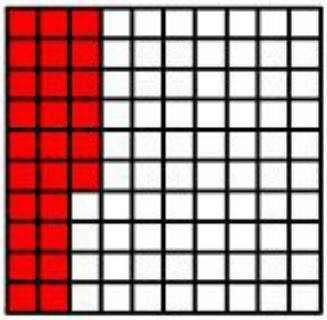

_____

b.

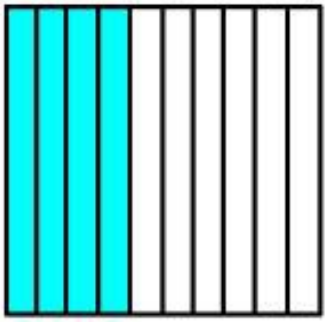

_____

c.

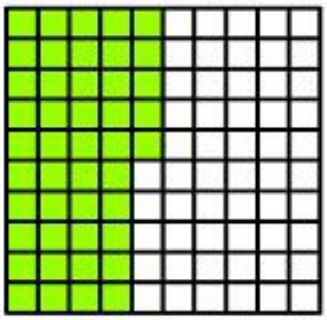

_____

d.

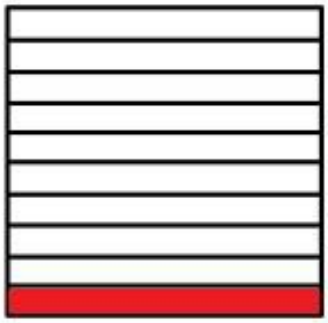

_____

e.

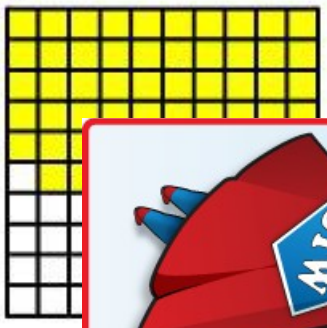

_____

f.

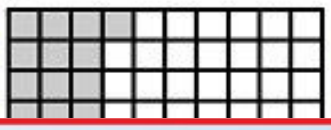

g.

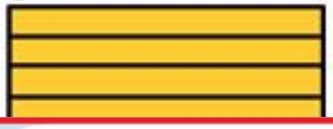

h.

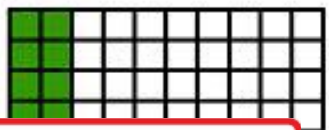

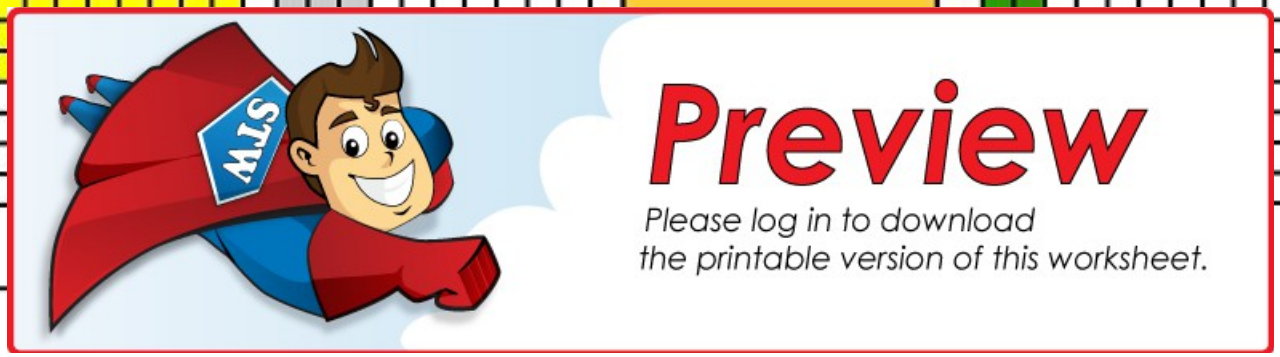

i.

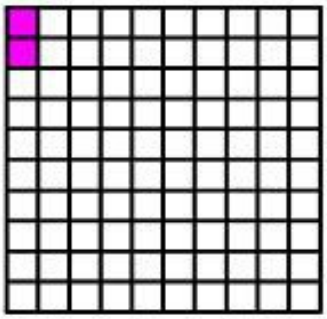

_____

j.

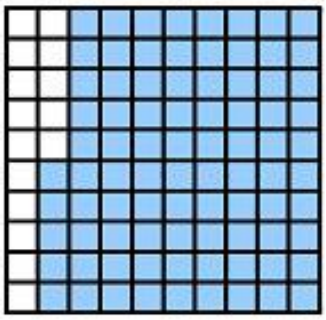

_____

k.

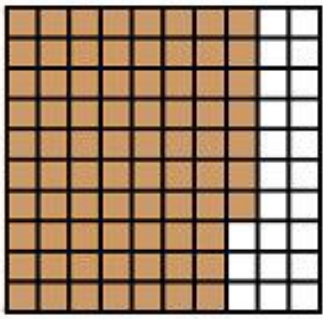

_____

l.

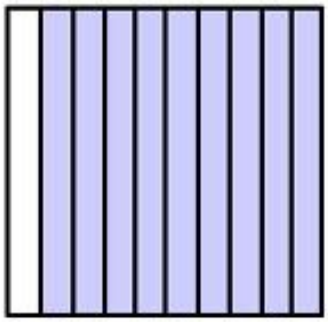

_____

ANSWER KEY

Decimals: Hundredths and Tenths

Write the decimal and the fraction of each shaded part.

a.

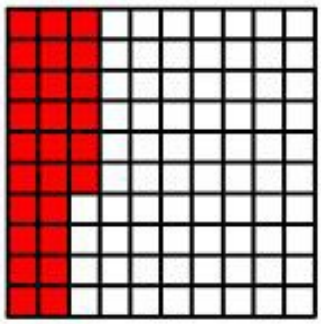

0.26 26/100

b.

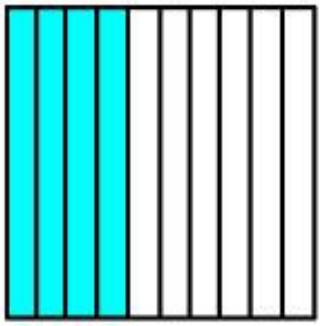

0.4 4/10

c.

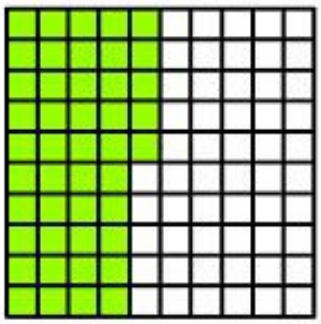

0.45 45/100

d.

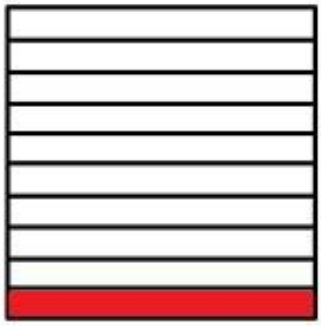

0.1 1/10

Preview

Please log in to download
the printable version of this worksheet.

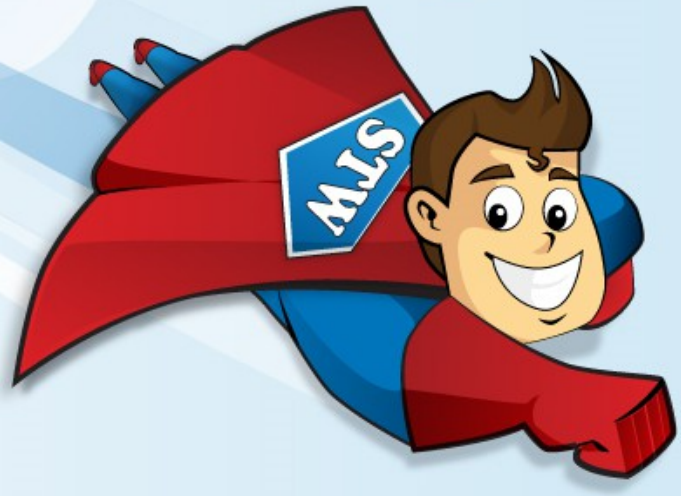