Name: _____

Volume Cubes

Count the cubes and write the volume of each shape.
The first one has been done for you as an example.

a.

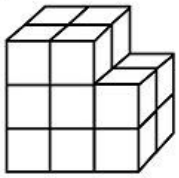

b.

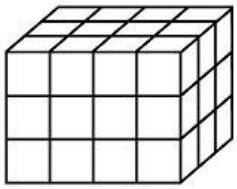

c.

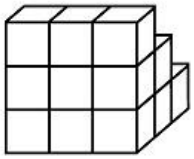

d.

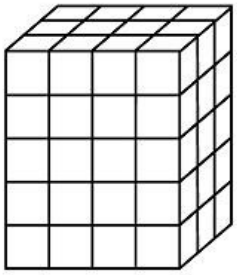

16 cubic units

e.

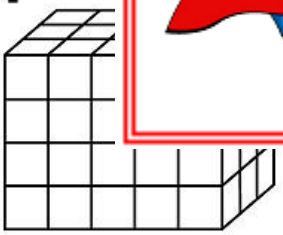

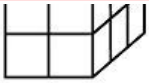

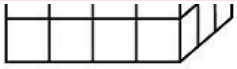

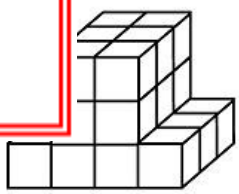

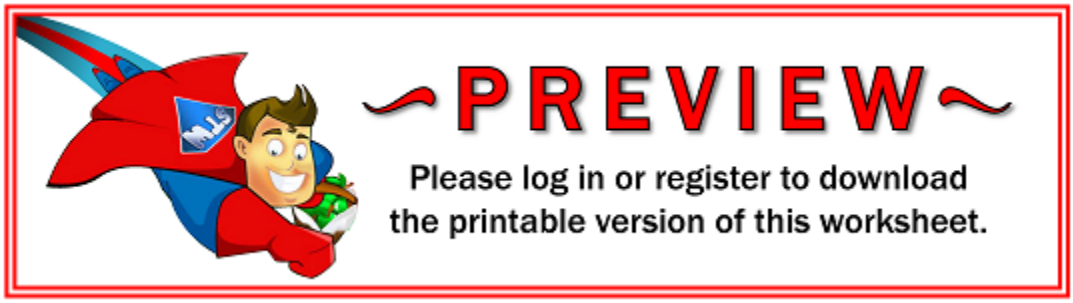

i.

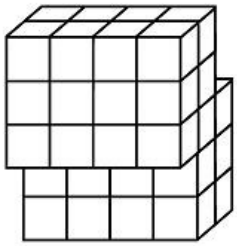

j.

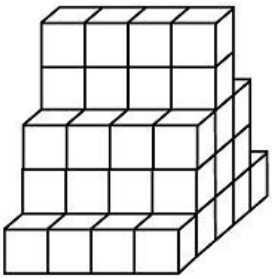

k.

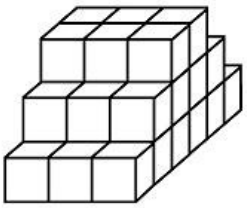

l.

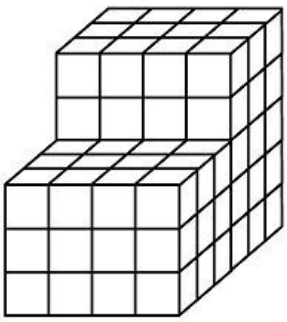

Name: _____

Volume Cubes - ANSWER KEY

Count the cubes and write the volume of each shape.
The first one has been done for you as an example.

a.

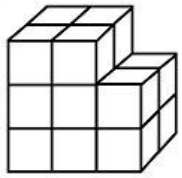

16 cubic units

b.

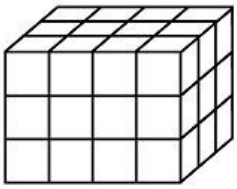

36 cubic units

c.

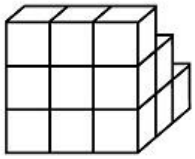

18 cubic units

d.

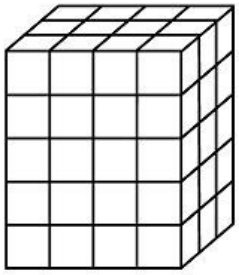

60 cubic units

e.

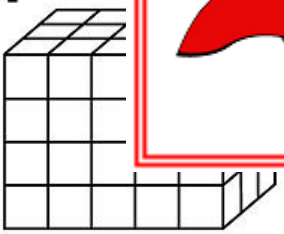

60 cubic units

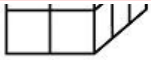

30 cubic units

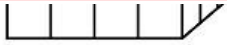

30 cubic units

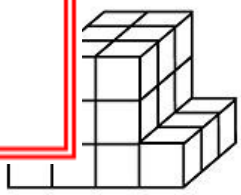

24 cubic units

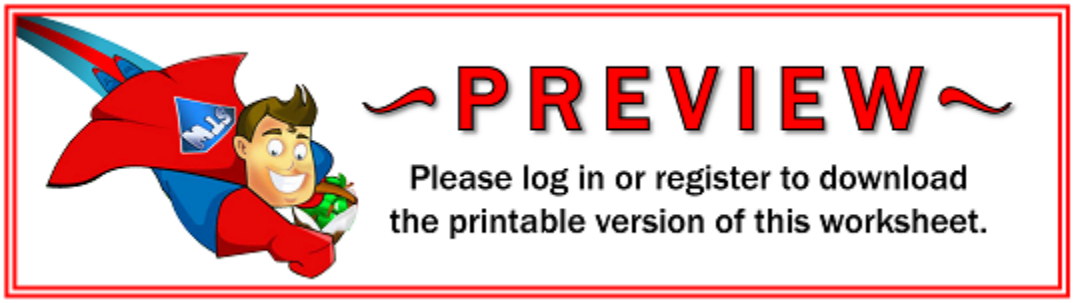

i.

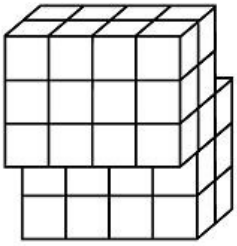

44 cubic units

j.

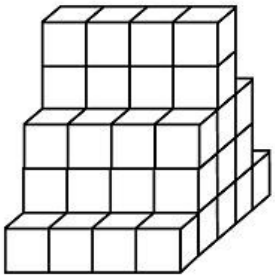

52 cubic units

k.

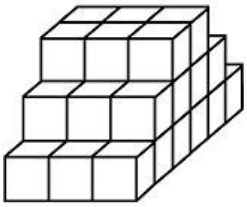

36 cubic units

l.

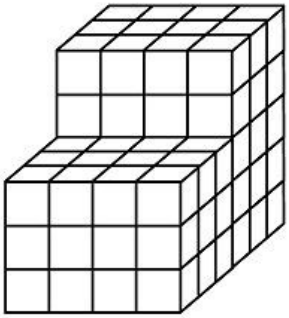

96 cubic units