Name: _____

# 4th of July Multiplication Arrays

Write the multiplication fact shown by each array.

**example**

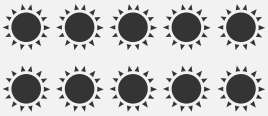

2 × 5 = 10

**a.**

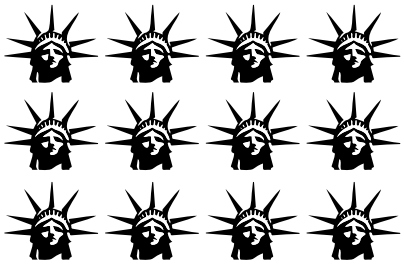

_____

**b.**

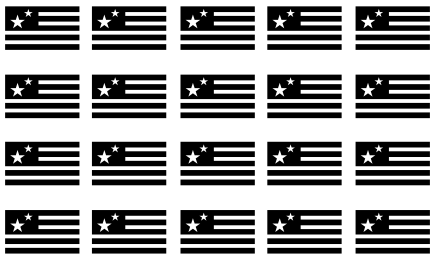

_____

**c.**

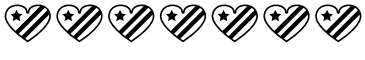

**d.**

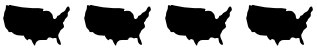

**e.**

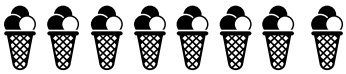


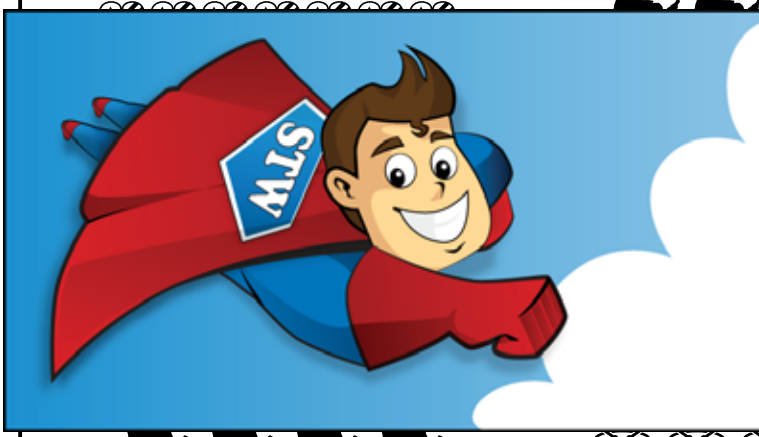


Preview

Please log in to download the printable version of this worksheet.


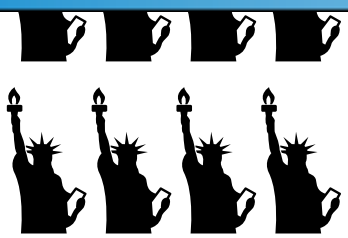

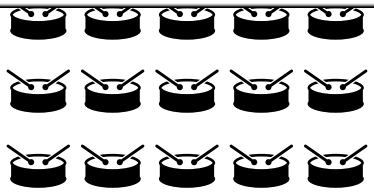

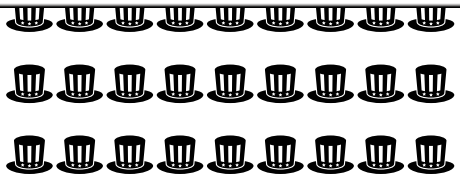

_____

_____

_____

**i.**

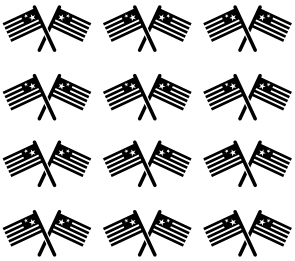

_____

**j.**

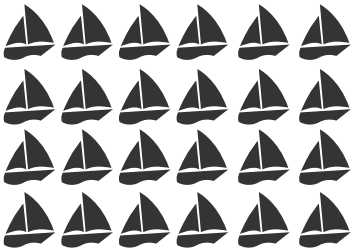

_____

**k.**

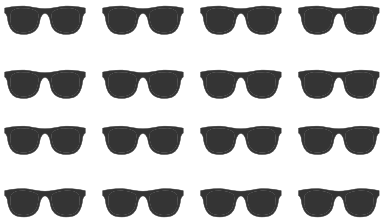

_____

ANSWER KEY

# 4th of July Multiplication Arrays

Write the multiplication fact shown by each array.

**example**

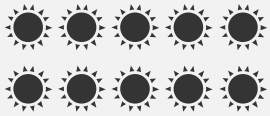

2 × 5 = 10

a.

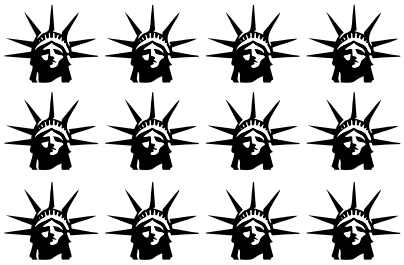

3 × 4 = 12

b.

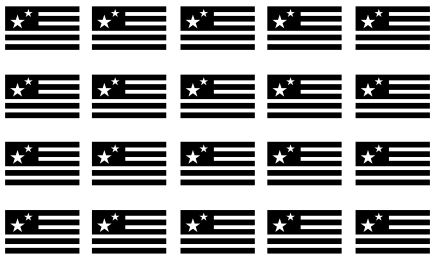

4 × 5 = 20

c.

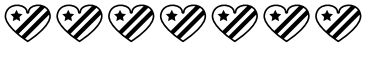

d.

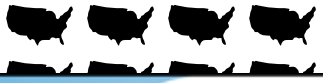

e.

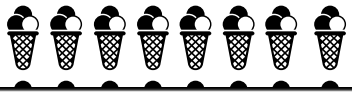

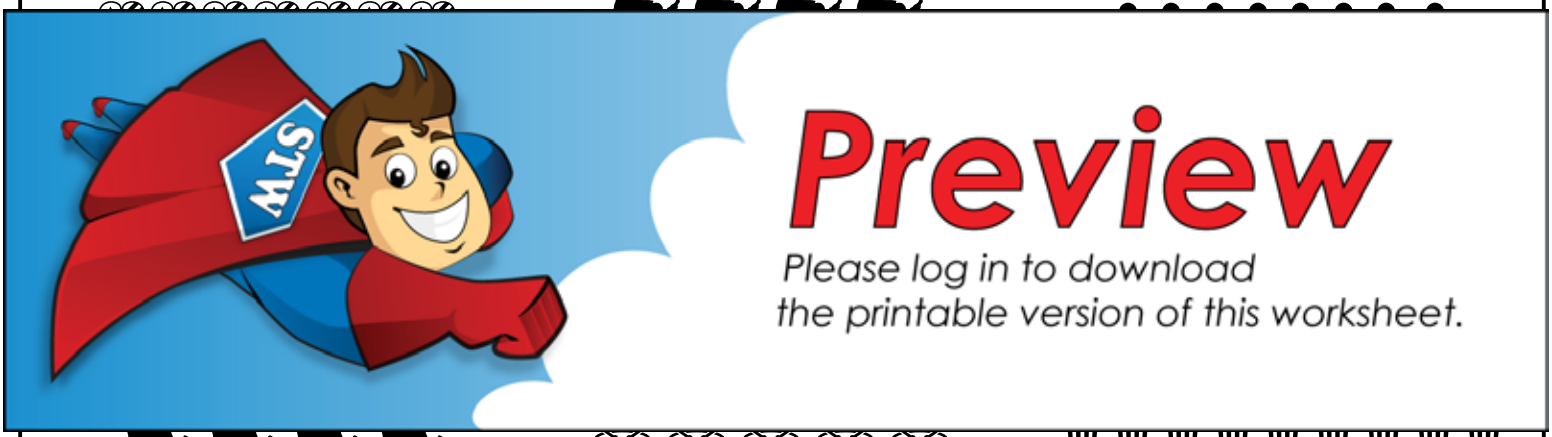


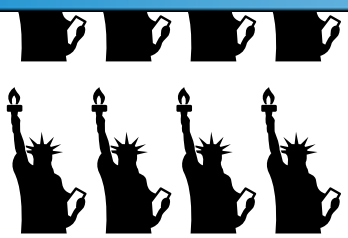

2 × 4 = 8

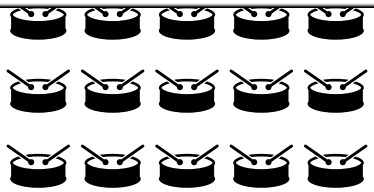

4 × 5 = 20

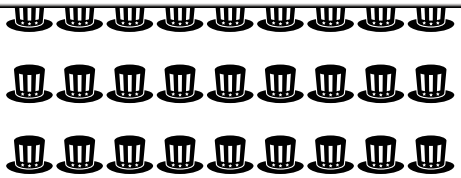

4 × 9 = 36

i.

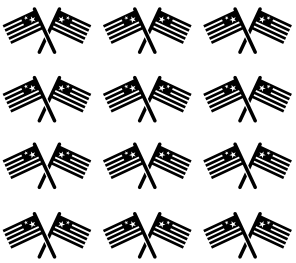

4 × 3 = 12

j.

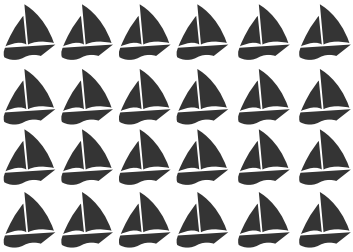

4 × 6 = 24

k.

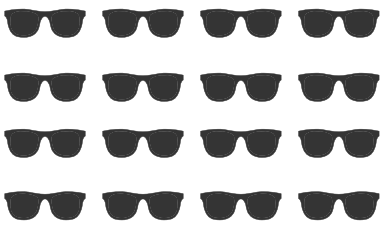

4 × 4 = 16