Name: _____

Summer Multiplication Arrays

Write the multiplication fact shown by each array.

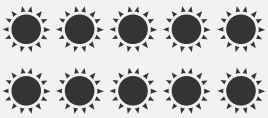

example

2 × 5 = 10

a.

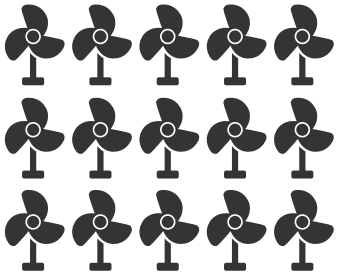

_____

b.

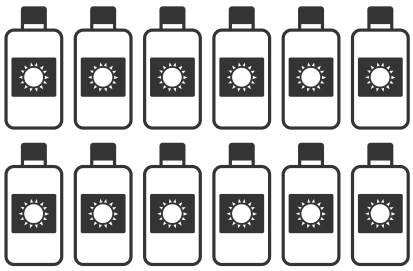

_____

c.

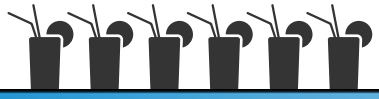

d.

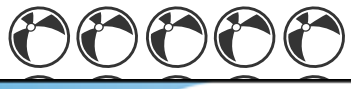

e.

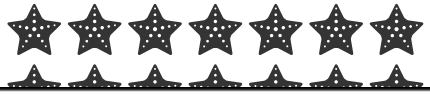

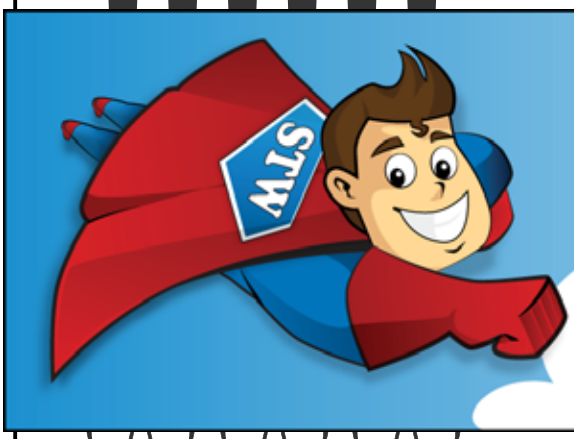

Preview

Please log in to download the printable version of this worksheet.

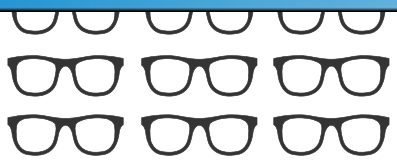

_____

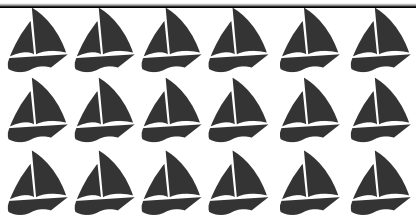

_____

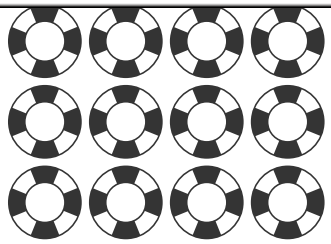

_____

i.

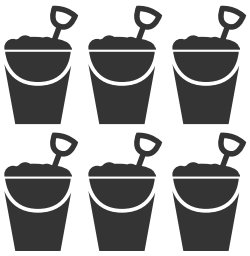

_____

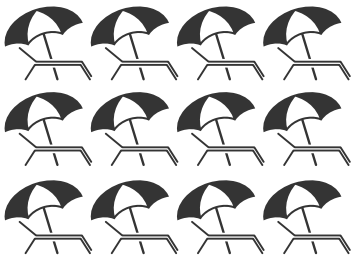

j.

_____

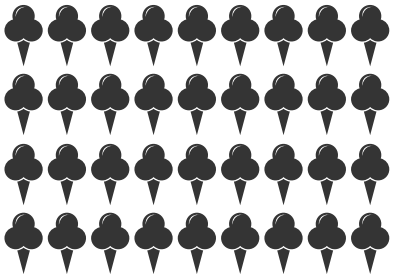

k.

_____

ANSWER KEY

Summer Multiplication Arrays

Write the multiplication fact shown by each array.

example

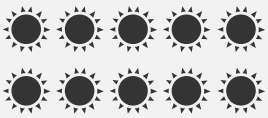

2 × 5 = 10

a.

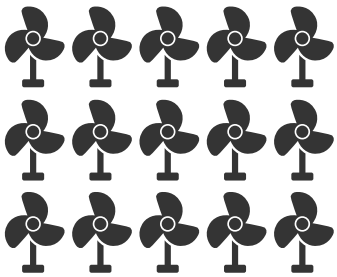

3 × 5 = 15

b.

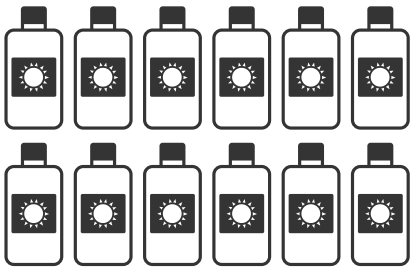

2 × 6 = 12

c.

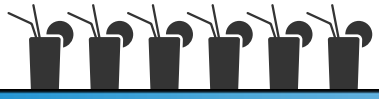

d.

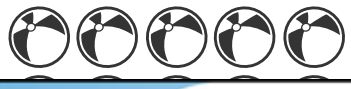

e.

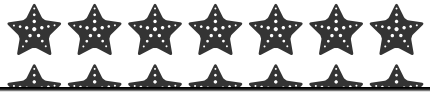

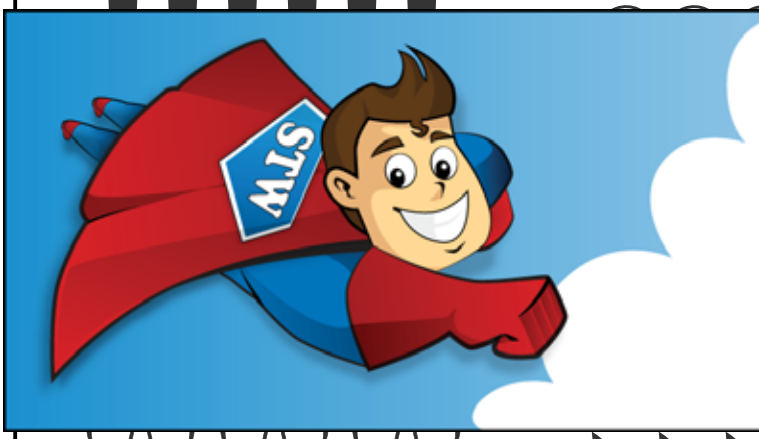

Preview

Please log in to download the printable version of this worksheet.

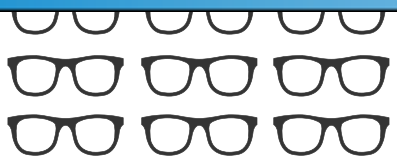

4 × 3 = 12

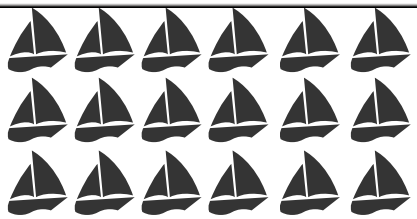

4 × 6 = 24

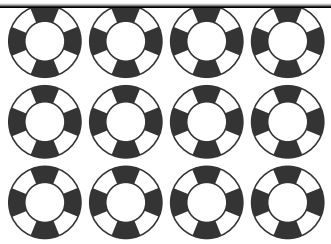

4 × 4 = 16

i.

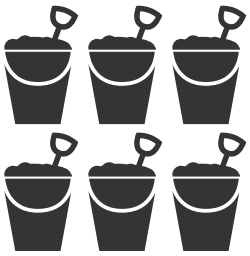

2 × 3 = 6

j.

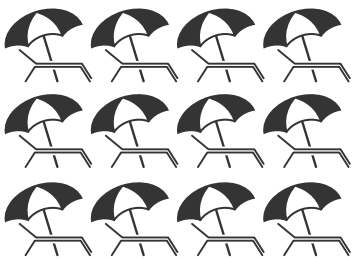

3 × 4 = 12

k.

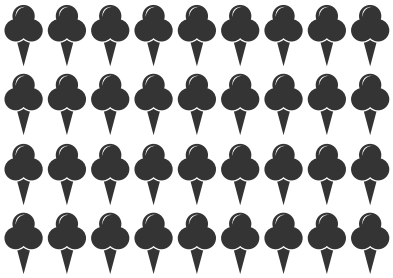

4 × 9 = 36