Name: _____

Snowman Number Bonds

Addition and Subtraction

Use addition and subtraction to fill in the missing number of each snowman number bond.

a.

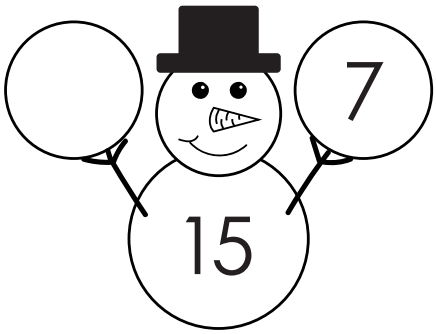

b.

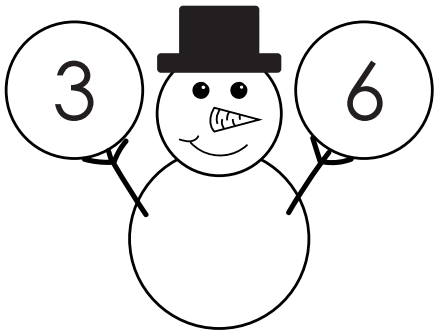

c.

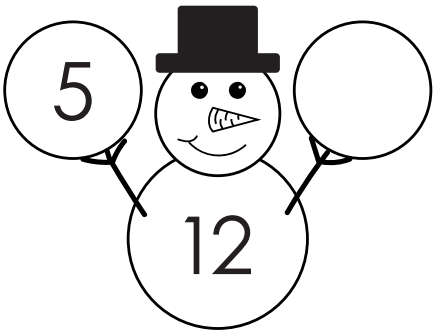

d.

e.

f.

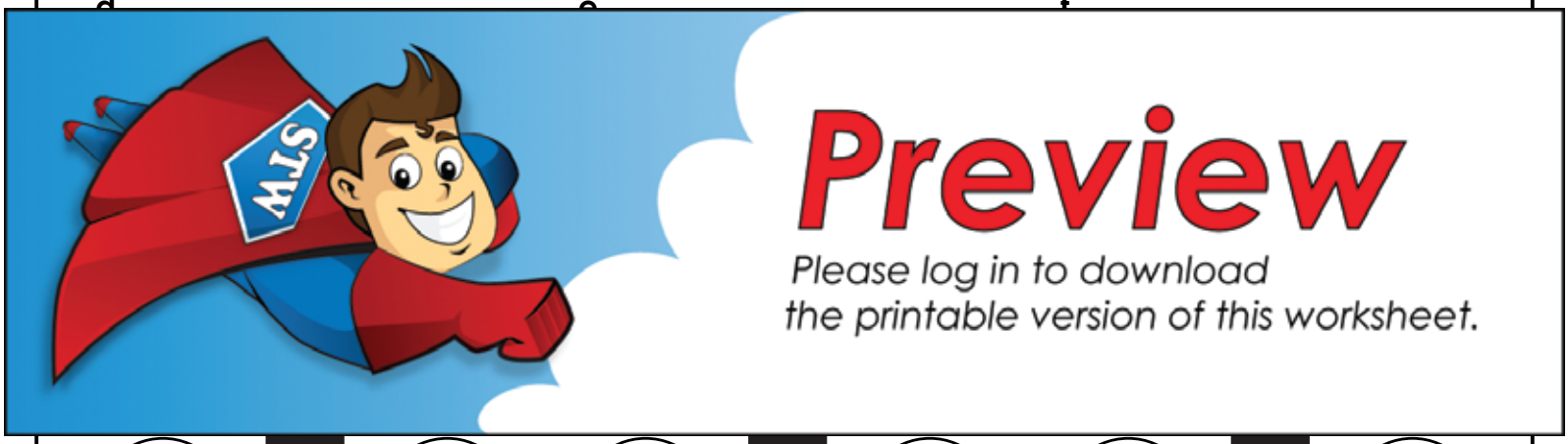

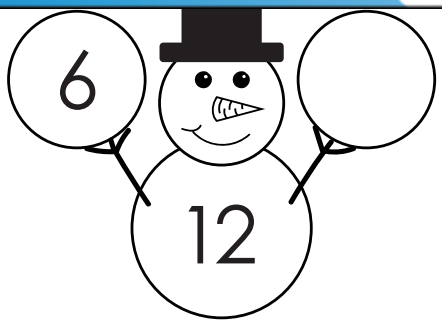

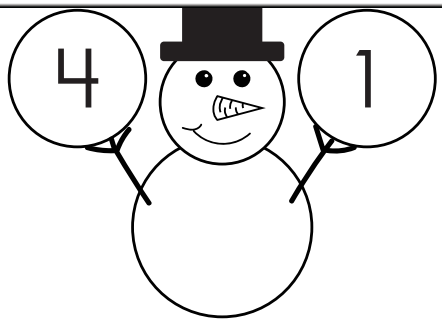

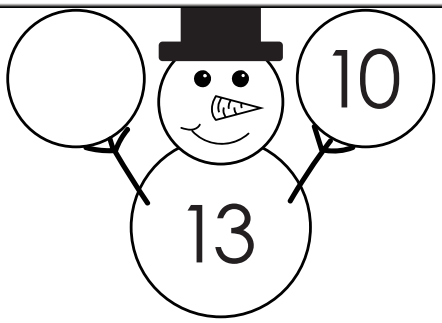

j.

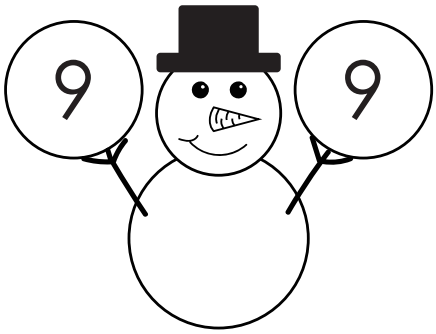

k.

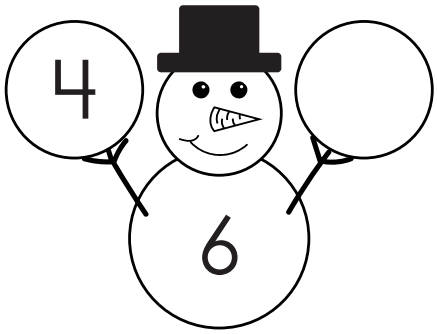

l.

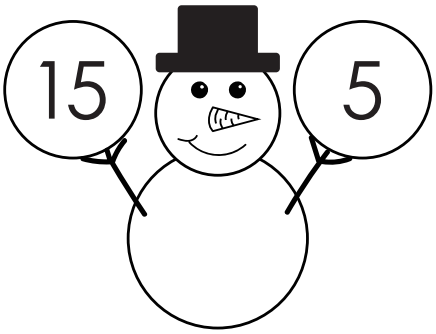

ANSWER KEY

Snowman Number Bonds

Addition and Subtraction

Use addition and subtraction to fill in the missing number of each snowman number bond.

a.

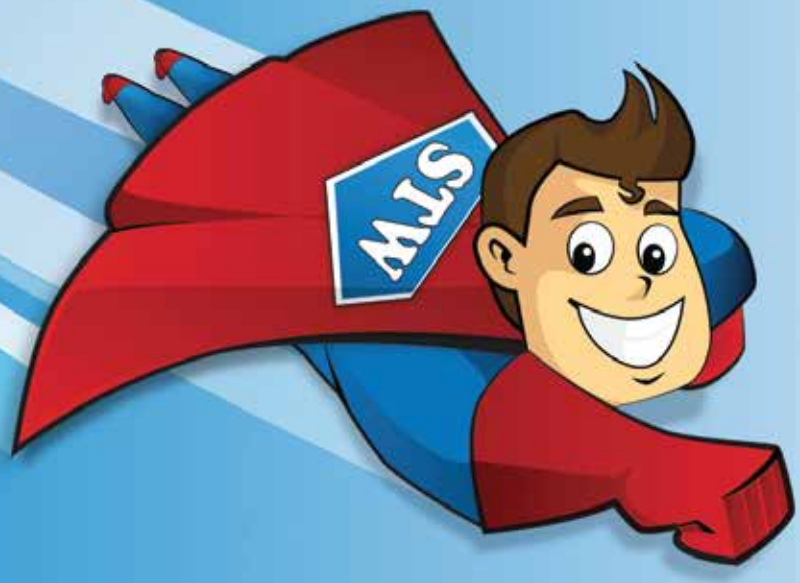

b.

c.

Preview

Please log in to download
the printable version of this worksheet.

18

6

20

KH