Name: _____

St. Patrick's Day Clocks

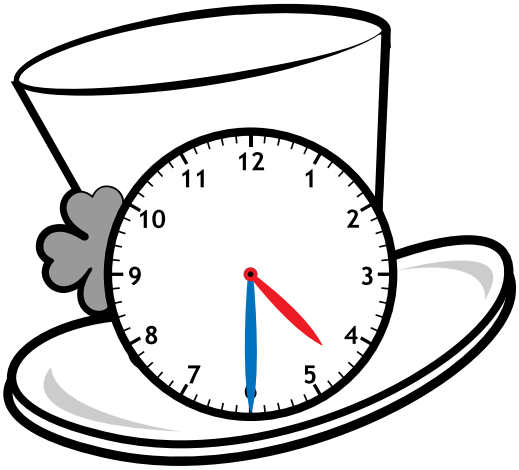

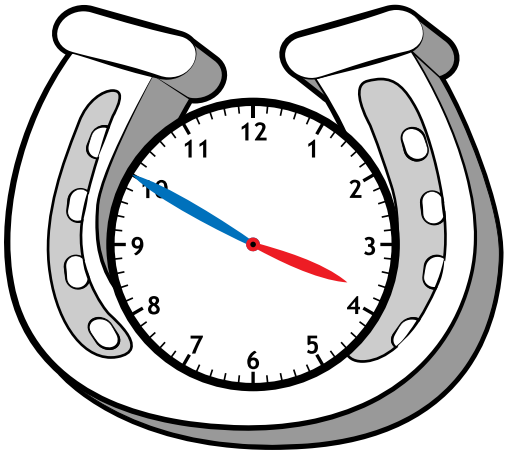

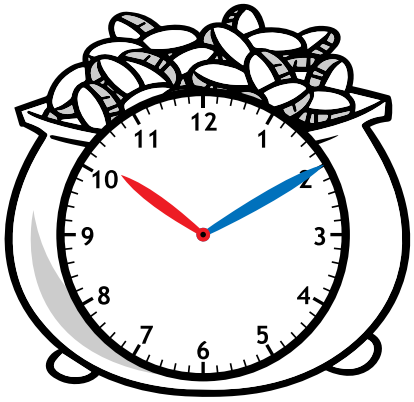

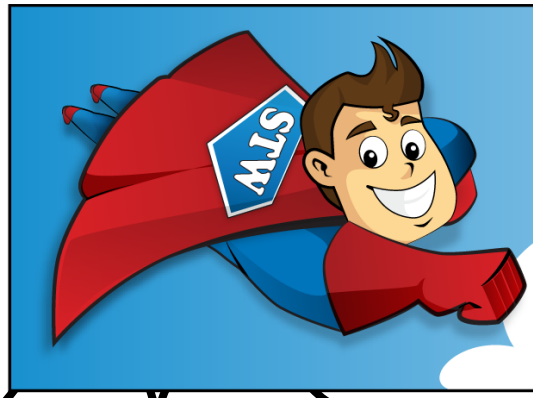

Write the time shown on the St. Patrick's Day clocks.

Preview

Please log in to download the printable version of this worksheet.

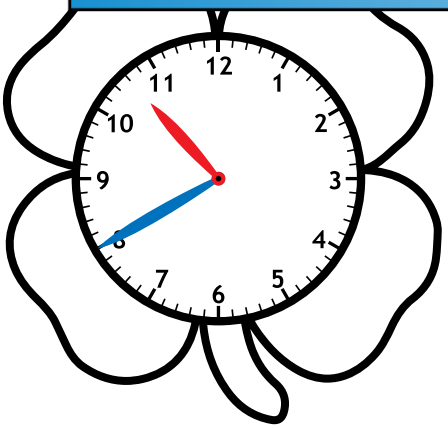

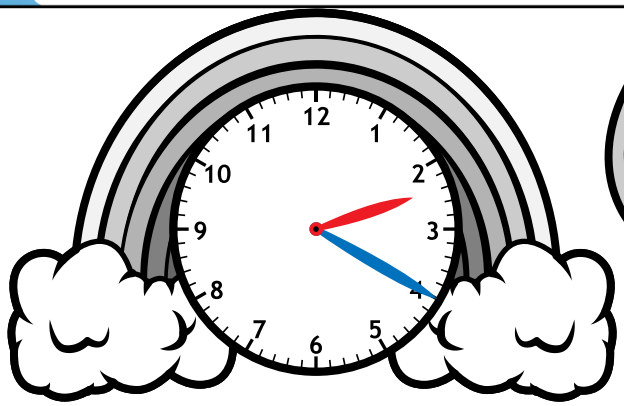

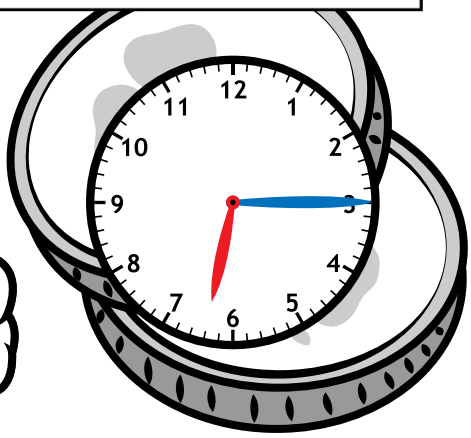

_____ _____ _____

ANSWER KEY

St. Patrick's Day Clocks

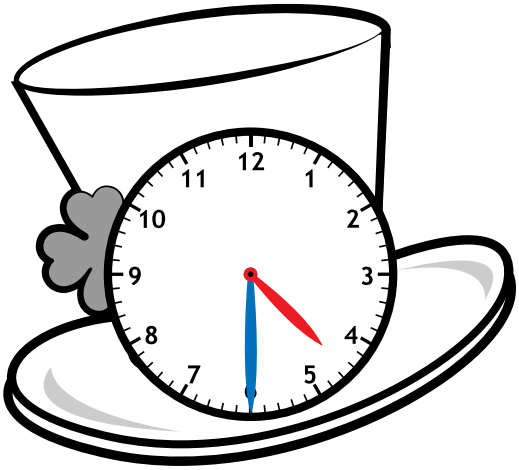

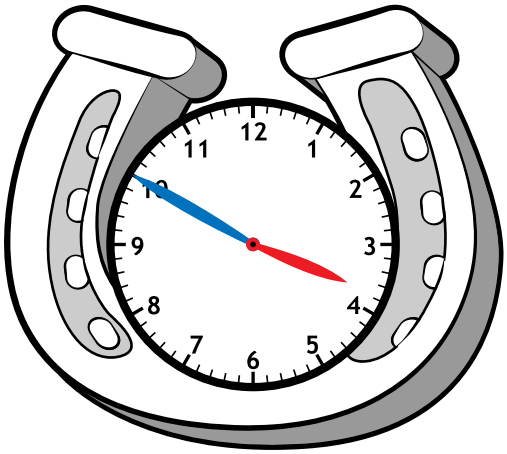

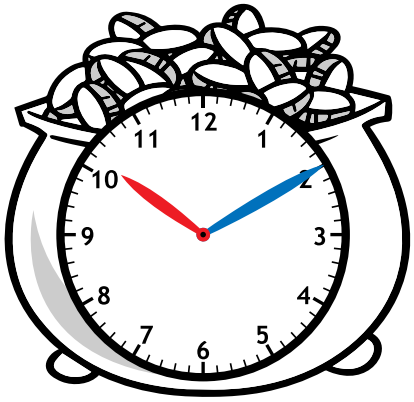

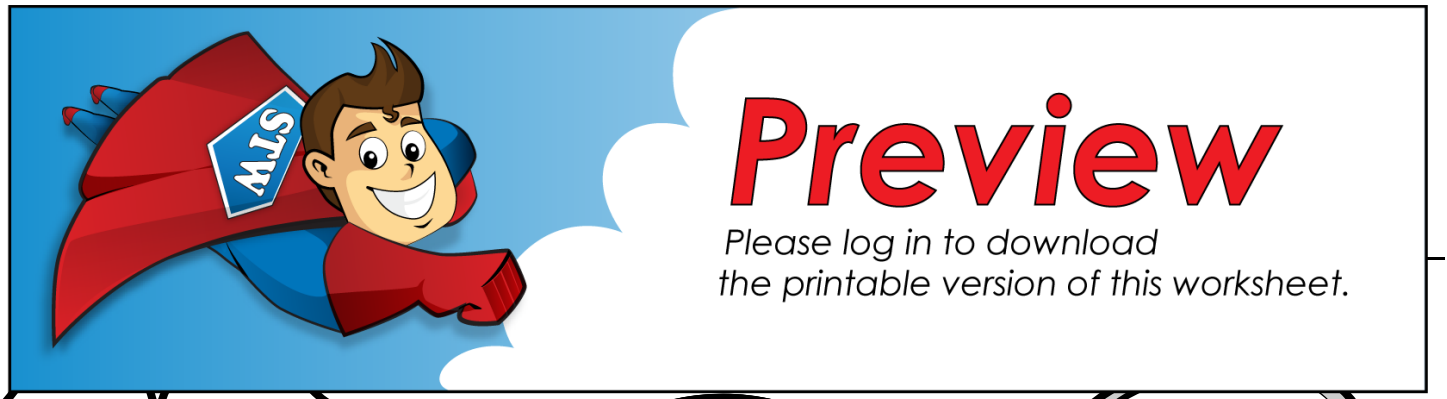

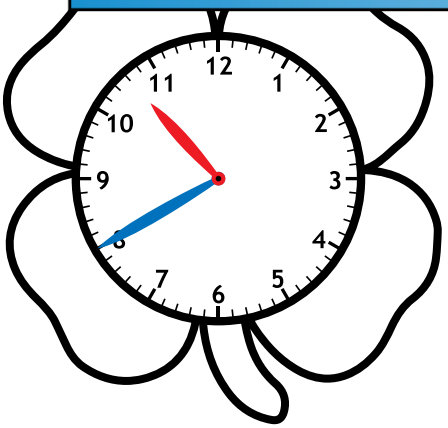

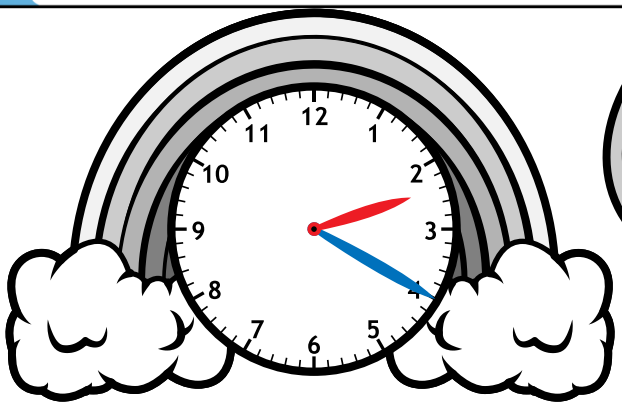

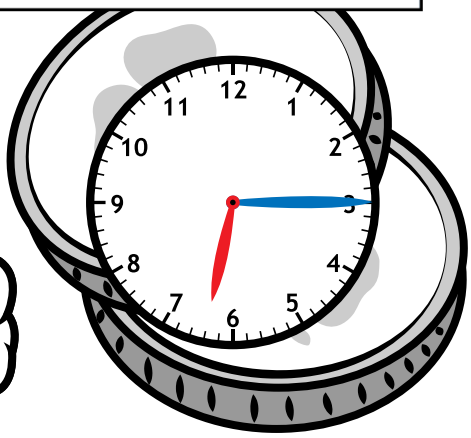

Write the time shown on the St. Patrick's Day clocks.

10:40 _____ 2:20 _____ 6:15 _____