Name: _____

Counting Tally Marks

Count the tally marks. Write the value of each set.

a. _____ 𝍸 |

b. _____ 𝍸 𝍸 ||

c. _____ 𝍸 𝍸 𝍸 |||

d. _____ 𝍸 𝍸 𝍸 𝍸

e. _____ ||||

f. _____ 𝍸 𝍸 𝍸 𝍸 ||

g. _____ 𝍸 𝍸 ||||

h. _____ 𝍸 𝍸 𝍸 𝍸 |||

ANSWER KEY

Counting Tally Marks

Count the tally marks. Write the value of each set.

a. 6 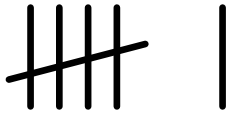

b. 12 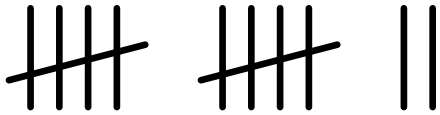

c. 18 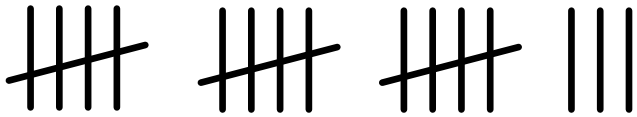

d. 20 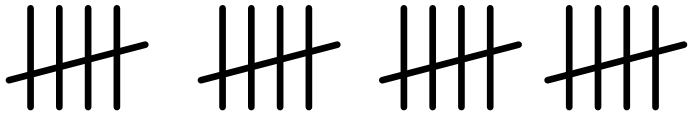

e. 4 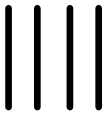

f. 22 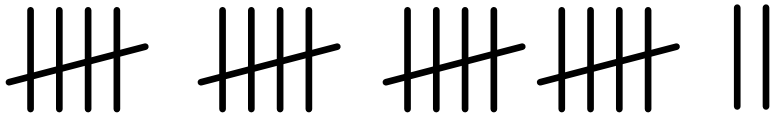

g. 14 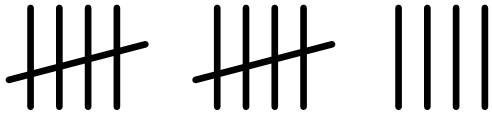

h. 23 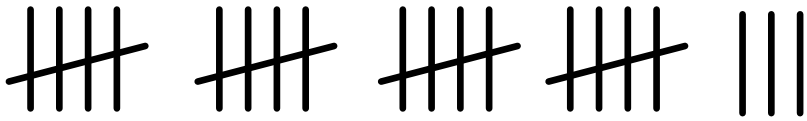