Name: _____

Elapsed Time

Complete the table by writing the time shown on the clocks and filling in the elapsed time.

Start Time	End Time	Elapsed Time
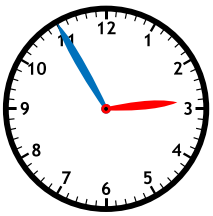 2:55	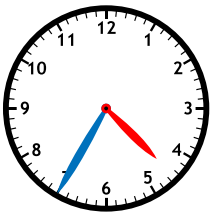 4:35	1 hour and 40 minutes
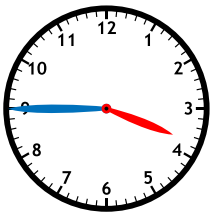 _____	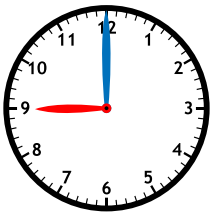 _____	_____
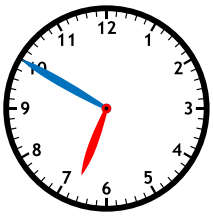 _____	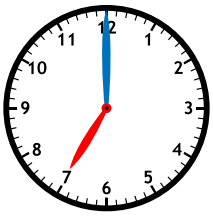 _____	_____

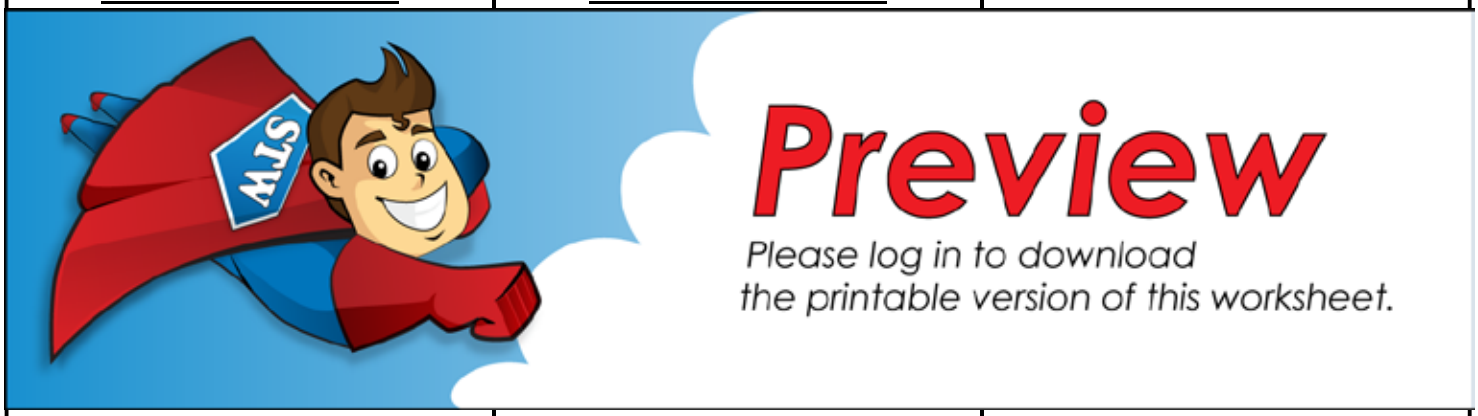

ANSWER KEY

Elapsed Time

Complete the table by writing the time shown on the clocks and filling in the elapsed time.

Start Time	End Time	Elapsed Time
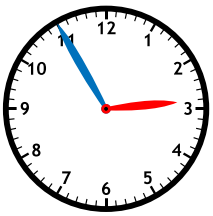 2:55	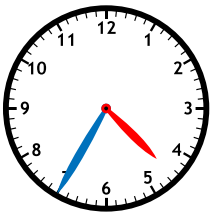 4:35	1 hour and 40 minutes
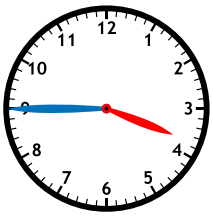 3:45	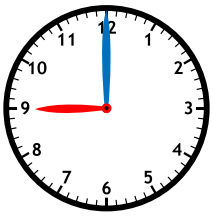 9:00	5 hours and 15 minutes
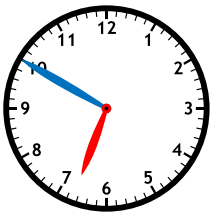 6:50	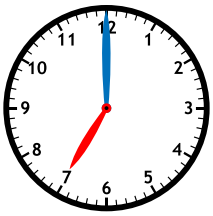 7:00	10 minutes

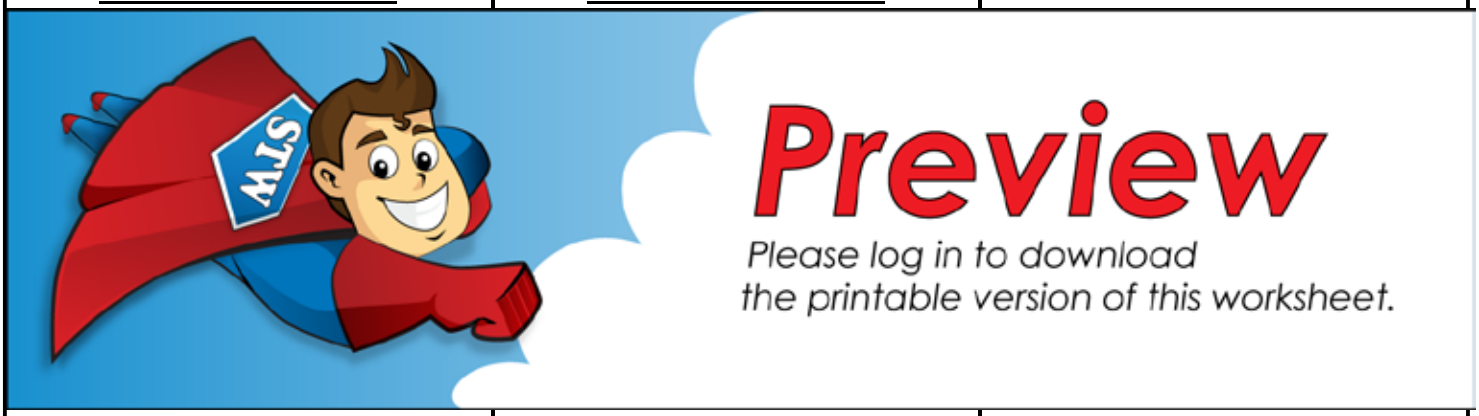