Name: _____

Valentine's Day Clocks

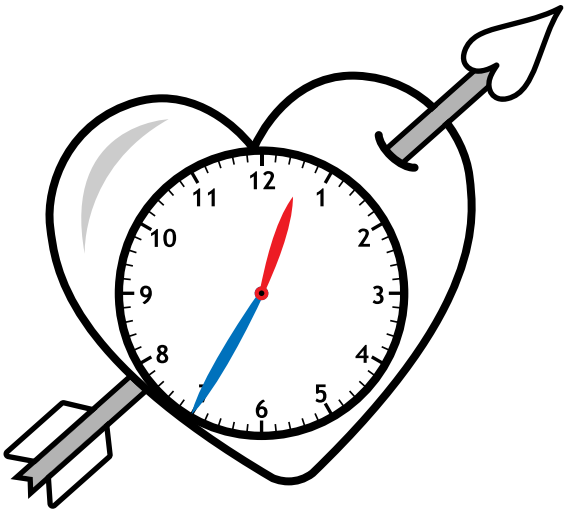

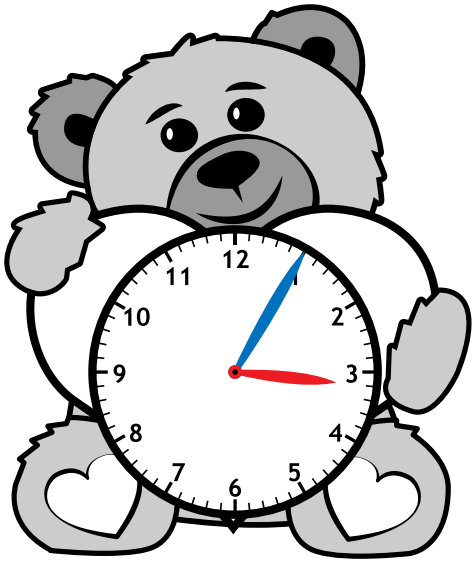

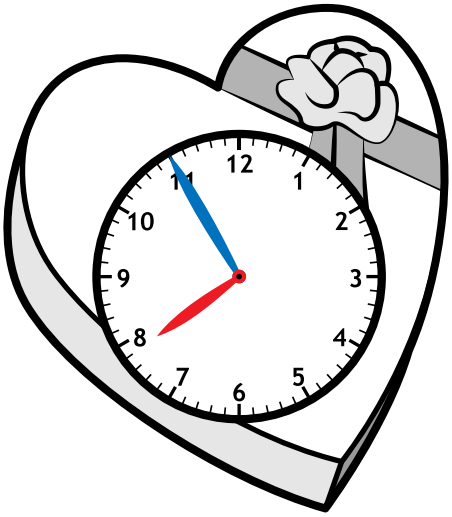

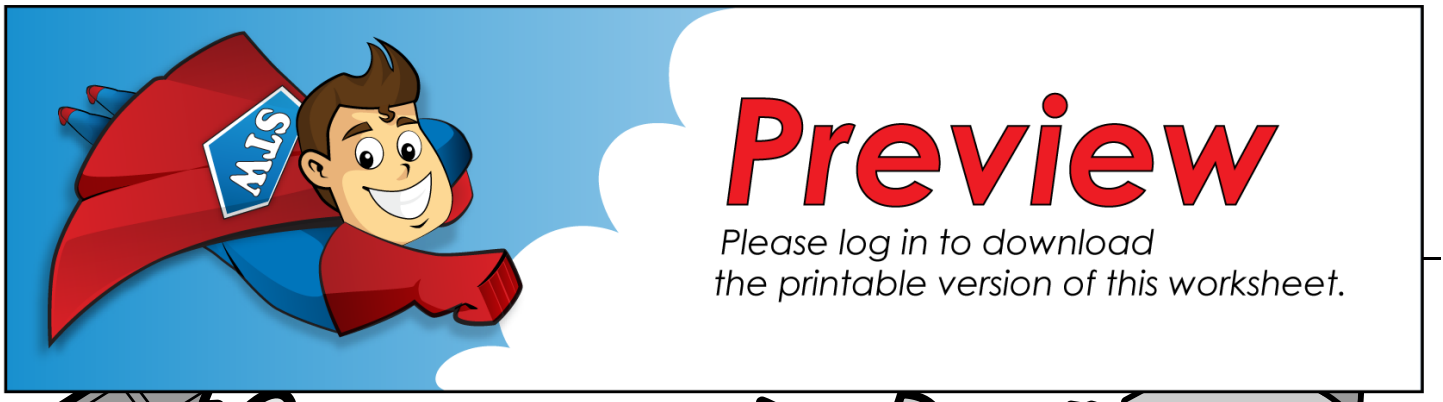

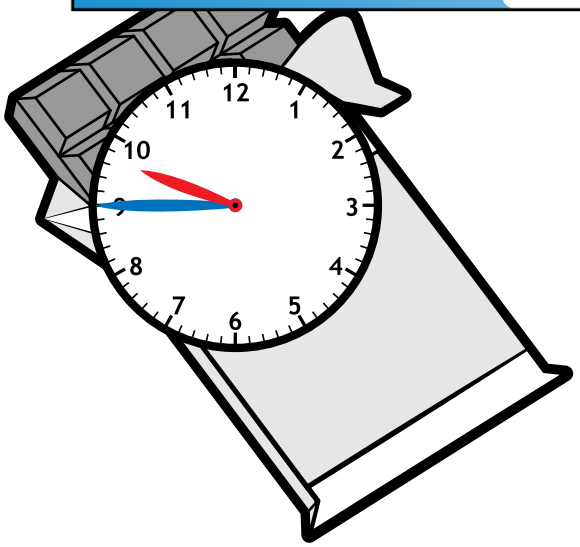

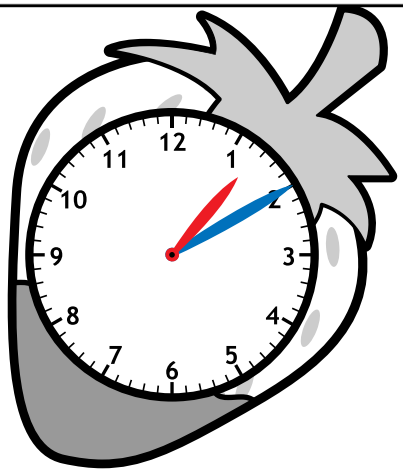

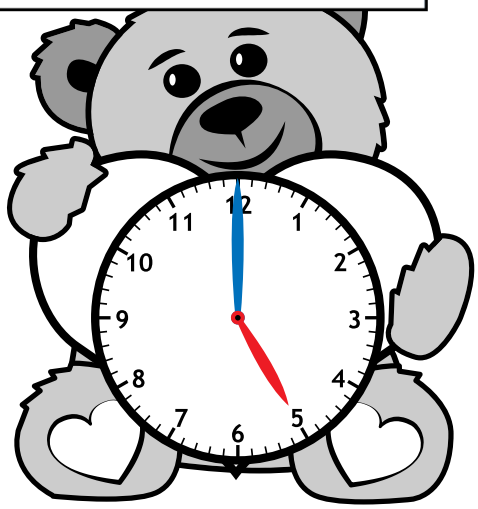

Write the time shown on the Valentine's Day clocks.

_____ _____ _____

ANSWER KEY

Valentine's Day Clocks

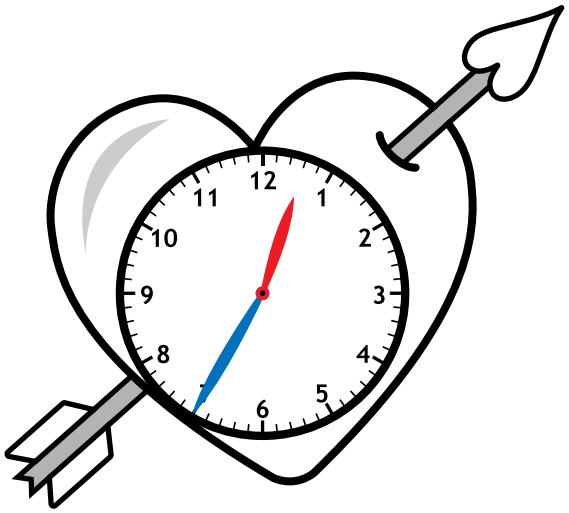

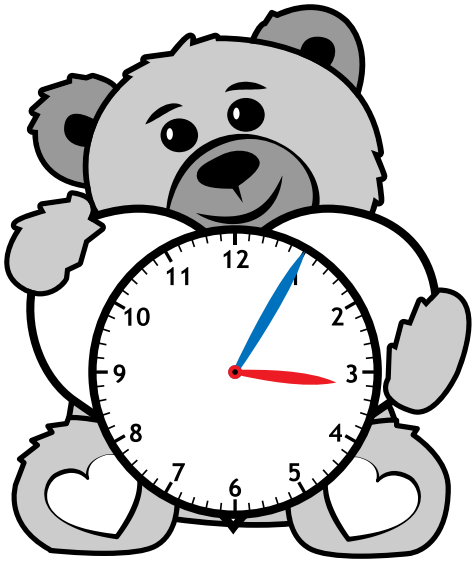

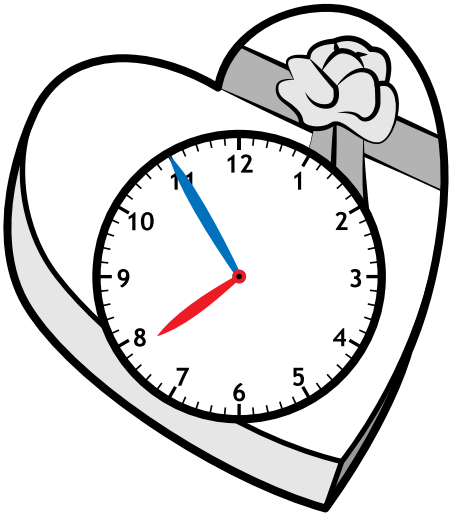

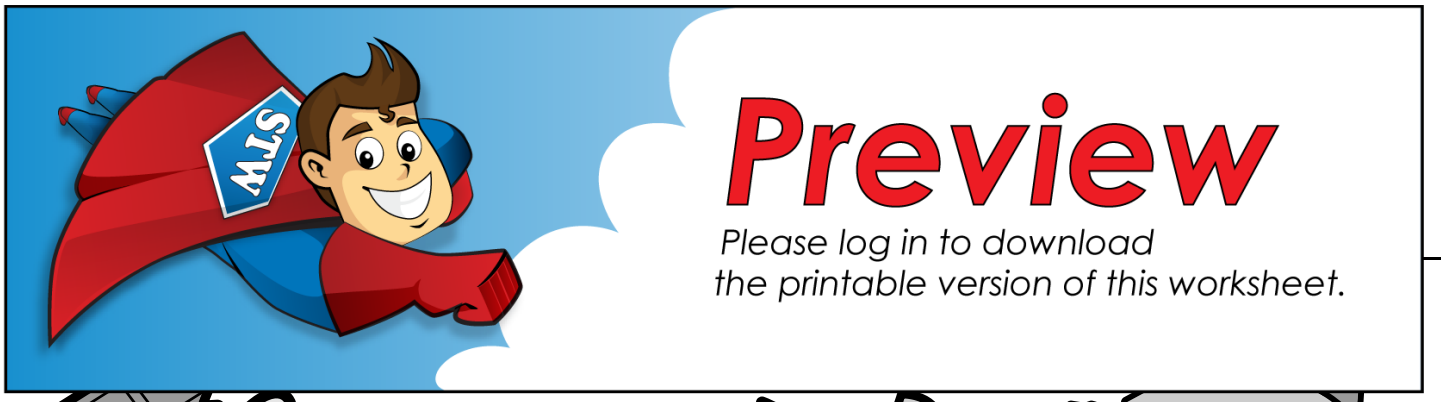

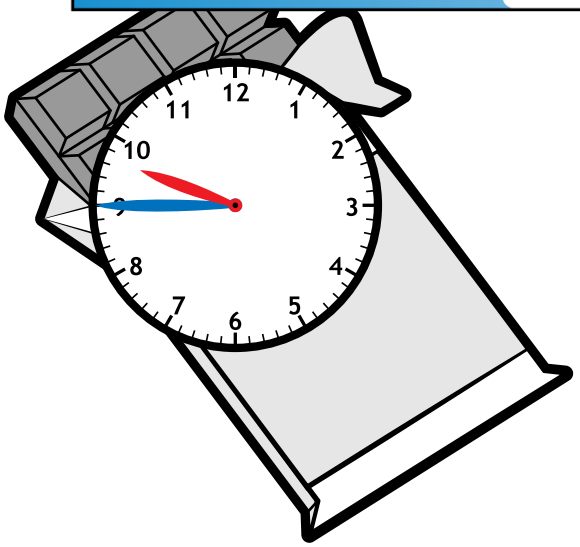

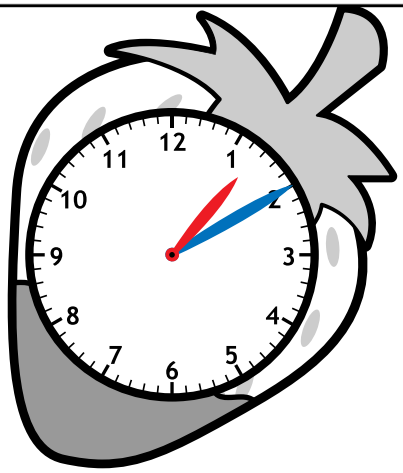

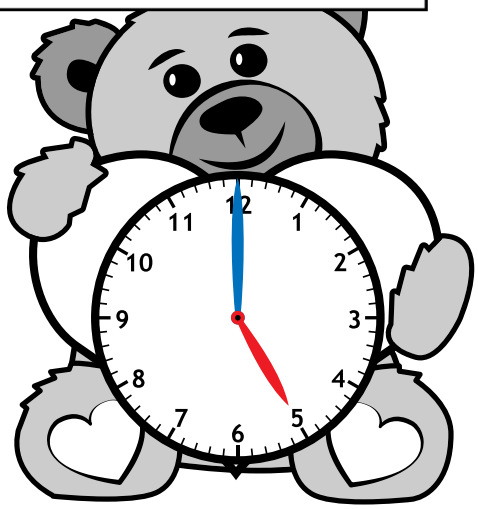

Write the time shown on the Valentine's Day clocks.

9:45 _____ 1:10 _____ 5:00 _____